Name: _____ Date: _____

SUBTRACTION

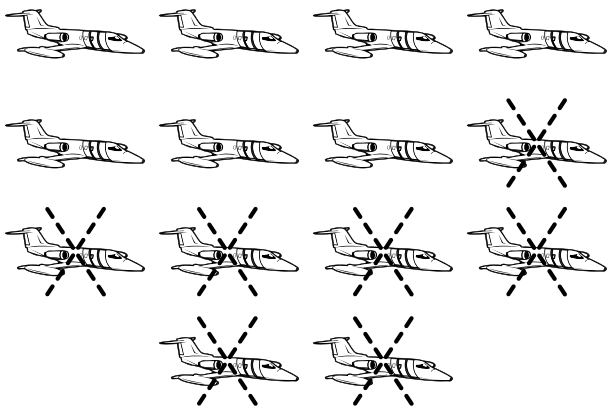

Directions: Cross out the correct number of items, then write the difference.

14 – 7 = 7

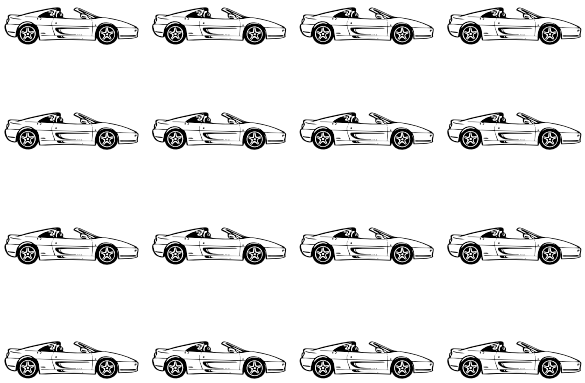

16 – 11 = ___

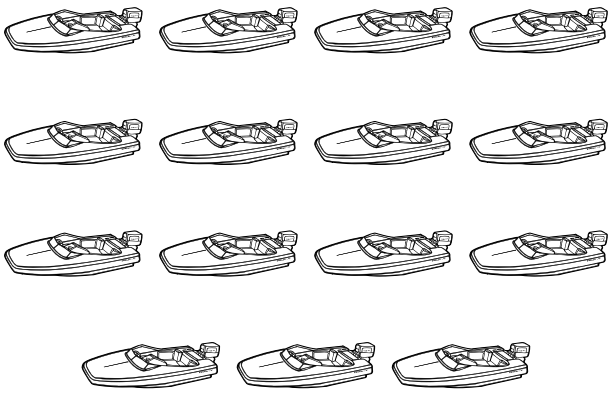

15 – 9 = ___

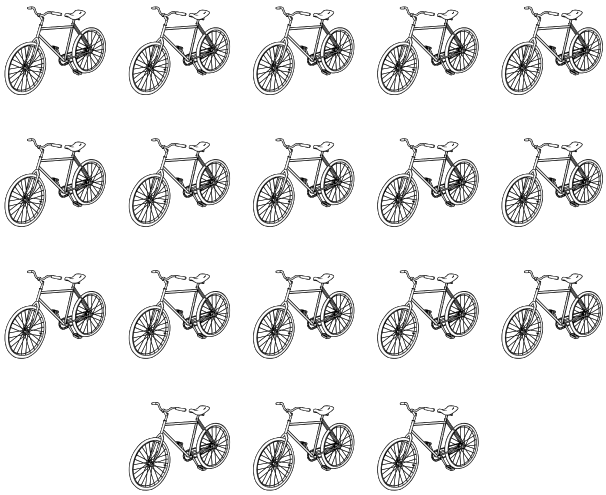

18 – 7 = ___